Optische Täuschungen

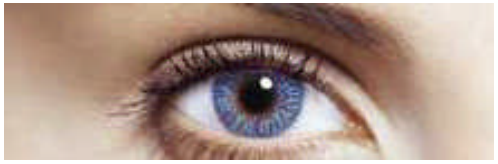

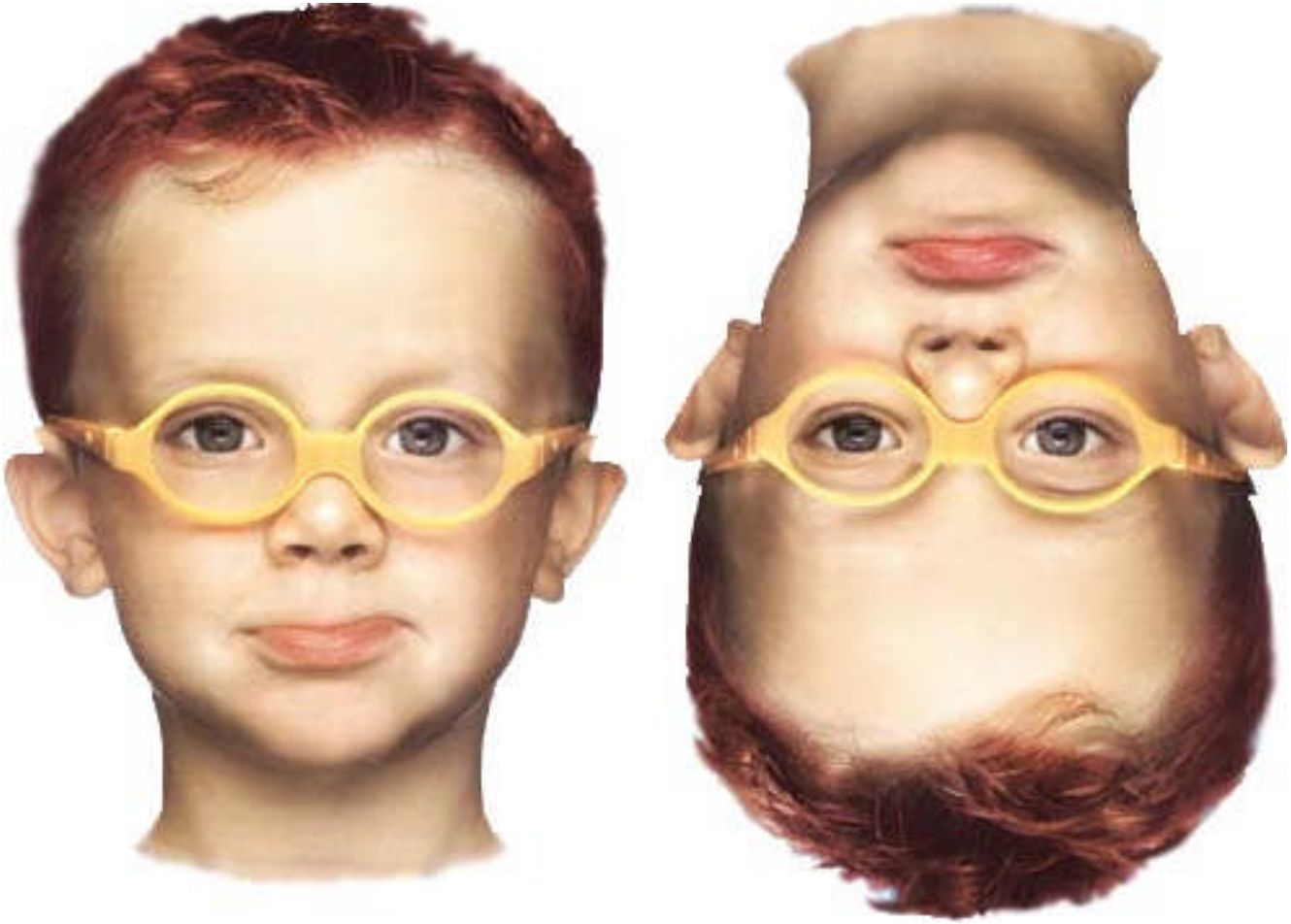

Ich finde meine Brille cool! Du auch?

Optische Täuschungen

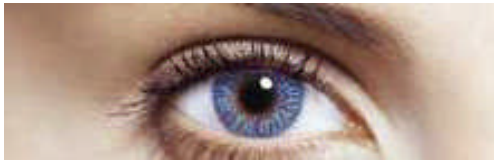

Sind die Linien parallel?

(1, 2)

1

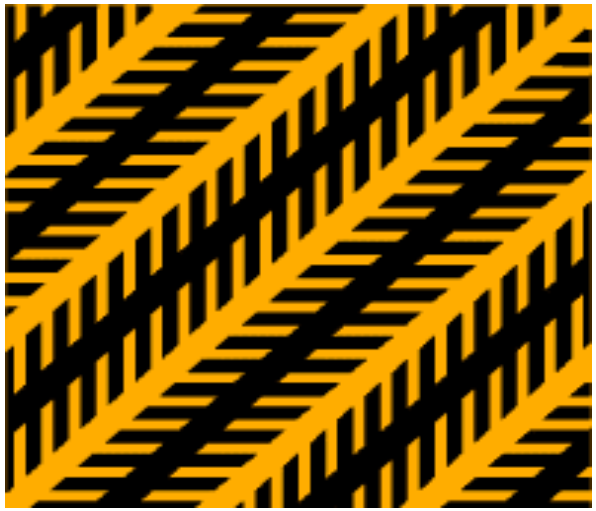

2

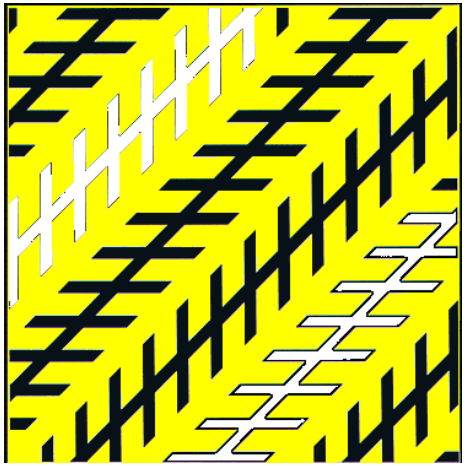

Was entdeckst du bei den Kreuzungen?

(3, 4)

4

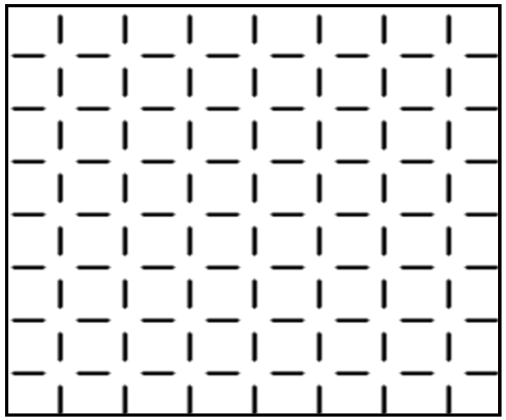

3

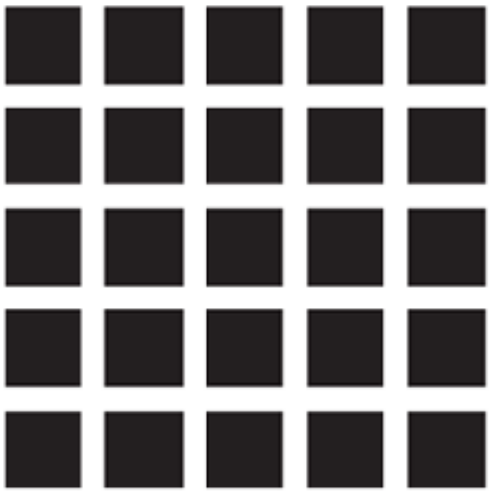

Optische Täuschungen

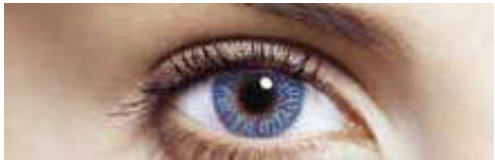

Was siehst du zuerst?

5

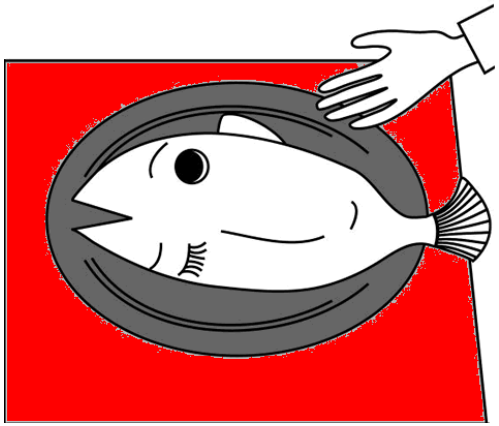

7

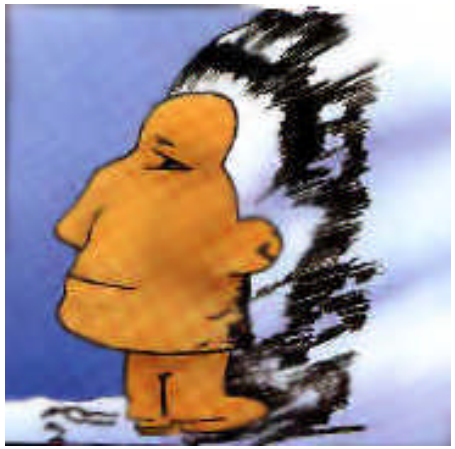

6

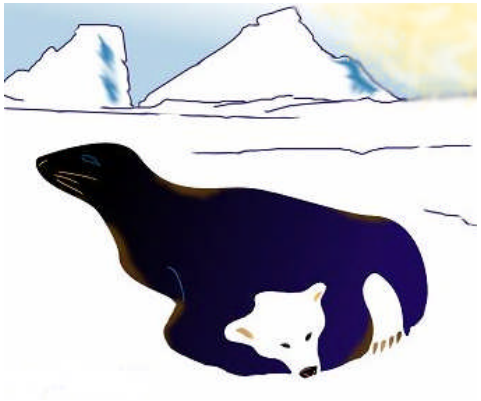

8

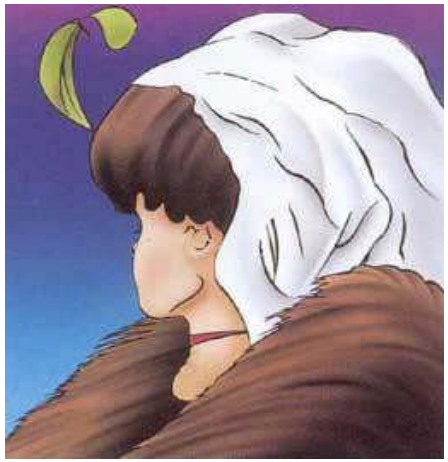

Optische Täuschungen

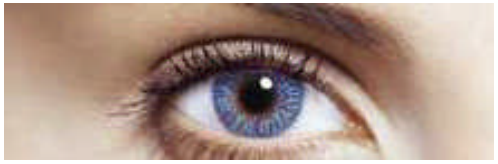

Was siehst du?

9

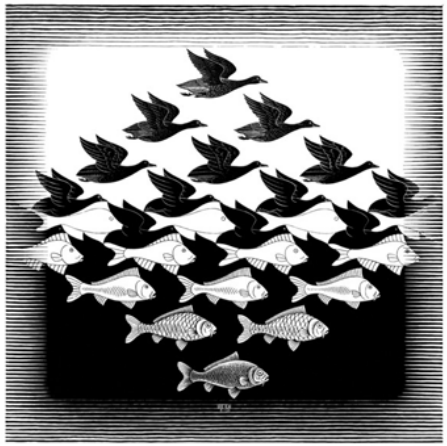

10

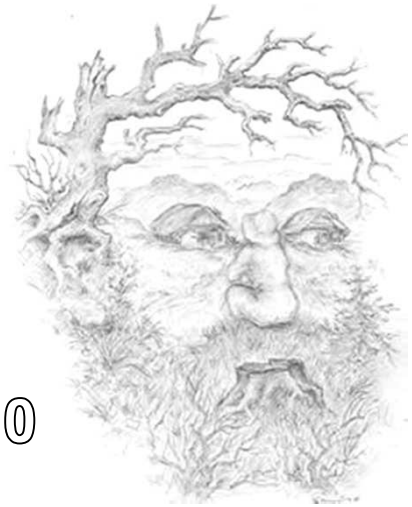

11

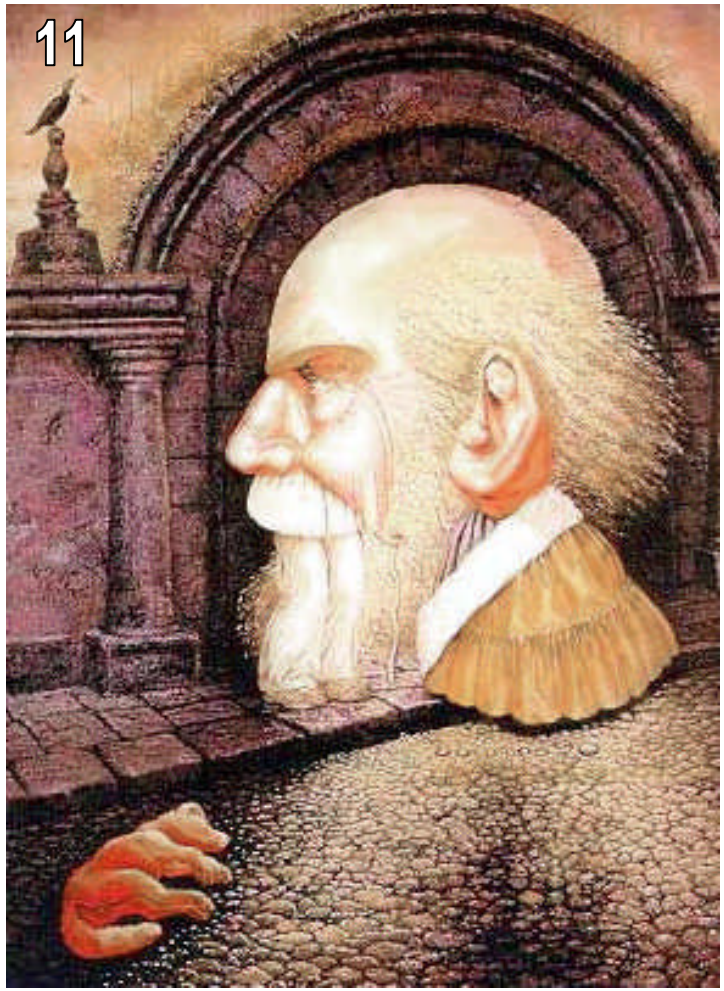

Optische Täuschungen

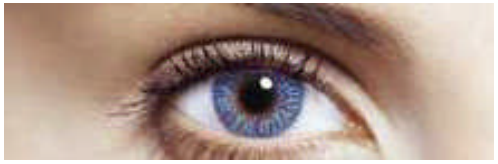

Bewegte Bilder?

12

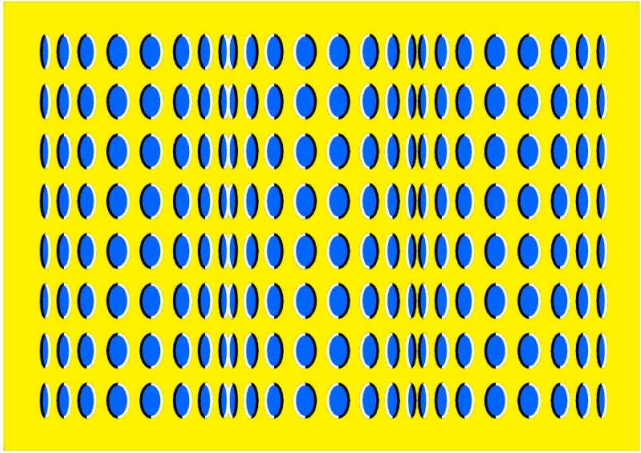

13

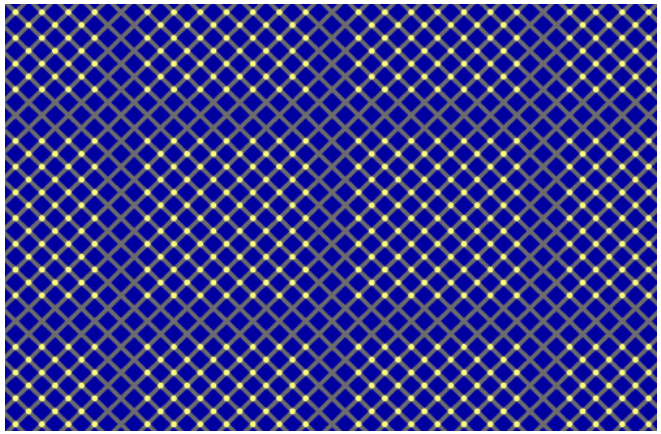

14

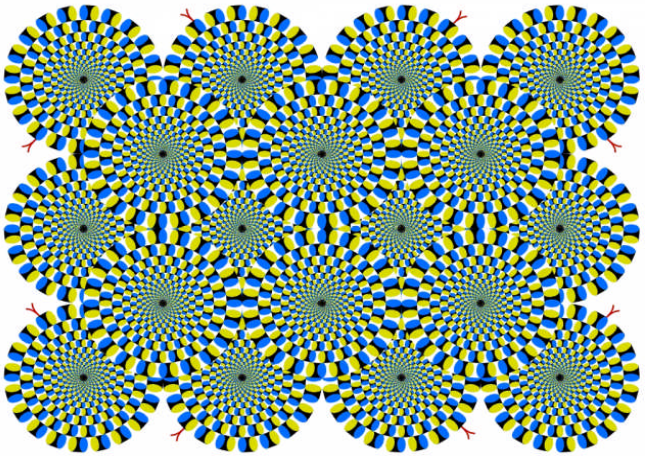

15

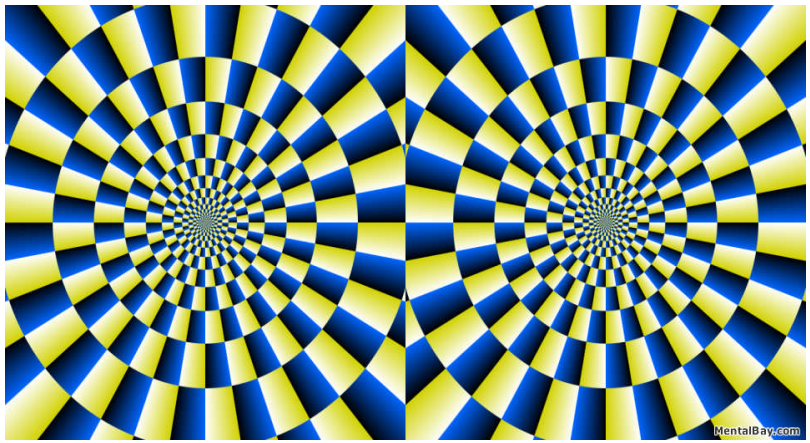

Optische Täuschungen

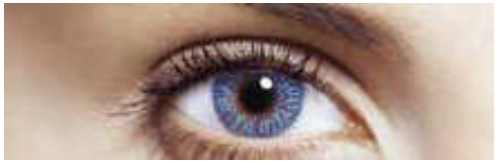

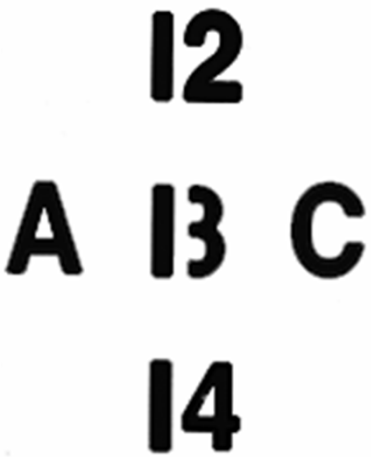

Was liest du hier?

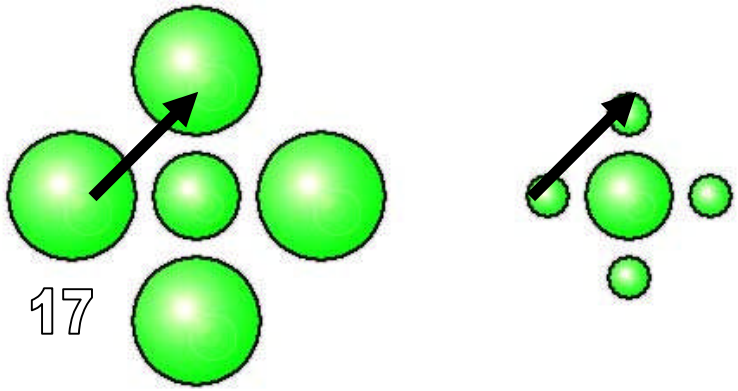

16

Welcher Kreis ist grösser? Rechts oder links?

17